Finding the Side Length of a Square

Area of Square	Square	Square Root of Area	Side Length of Square
1	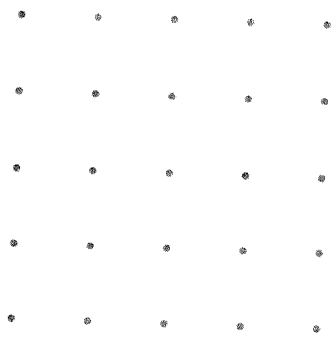	$\sqrt{1}$	1
4	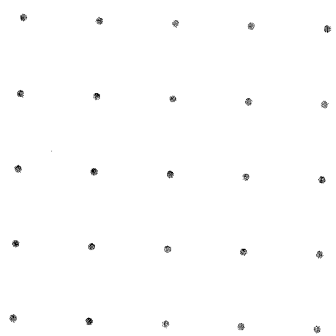		

9	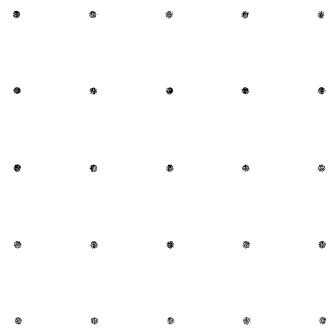		
16	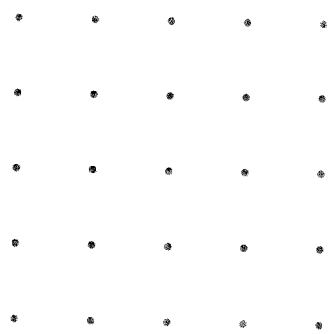		

2	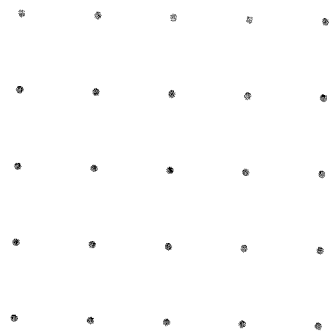		
5	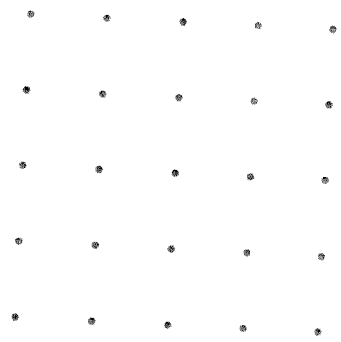		

8	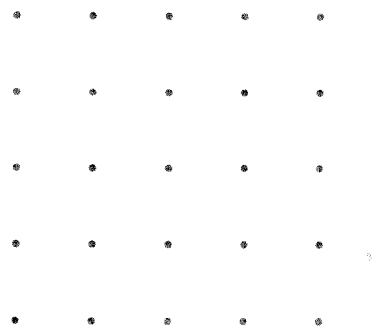		
10	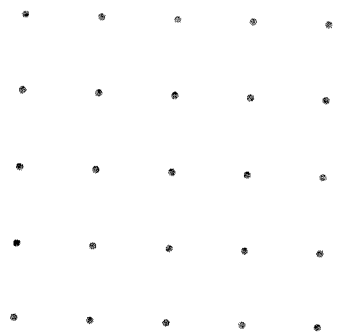		